Year 6

Monday 6th July 2020

Maths

LO: Ratio Revision

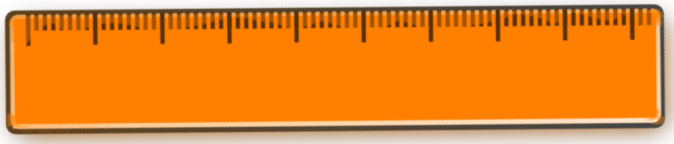

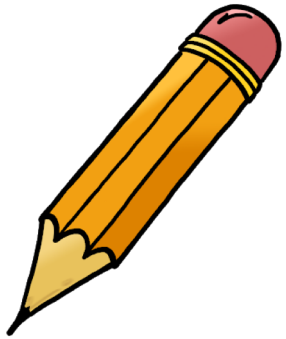

The video of this lesson is available here – Summer Term – Week 10 - lesson 1

This link works on the printable version and is available above the PowerPoint.

You will need to watch this video to learn the skills you need in this lesson.

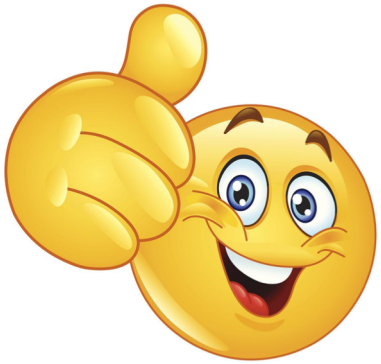

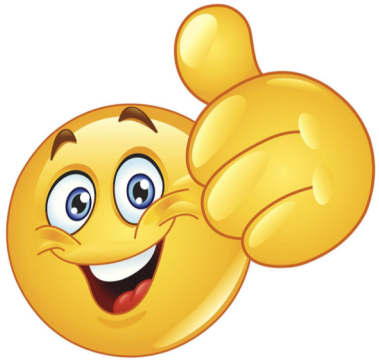

The independent work continues on the next two slides. There are 7 questions and 1 extension.

(Espanol - siete preguntas y una extensión)

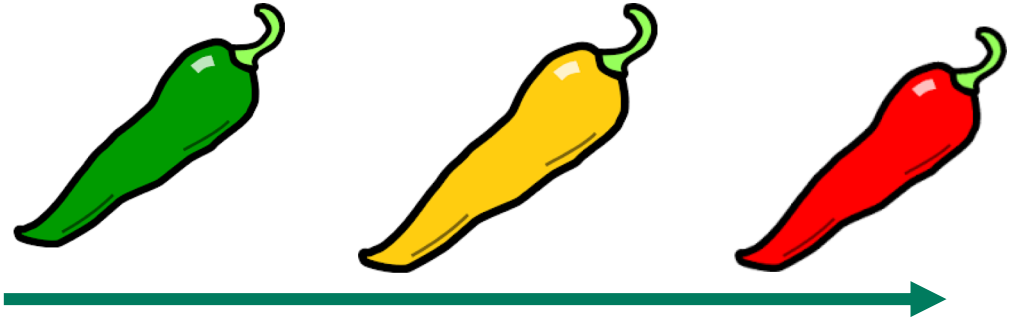

The chili suggests a good starting point depending on how confident you are feeling. If you have time you can complete all the independent work!

Introducing the ratio symbol

1 The ratios show shaded parts to non-shaded parts.

Match the ratios, statements and bar models.

2 : 3	five to two	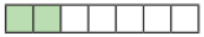
5 : 2	three to two	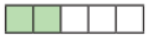
2 : 5	two to three	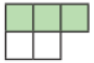
3 : 2	two to five	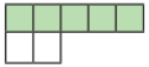

2

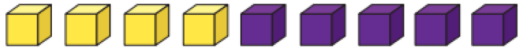

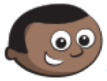

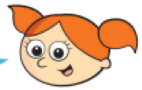

The ratio of purple to yellow is 5 : 4

Mo

It is 4 : 5

Alex

Who is correct? _____

Explain your answer.

_____

_____

3

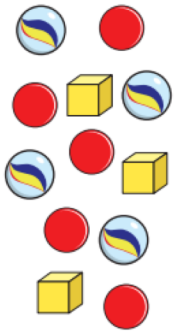

Dani has some counters, cubes and marbles.

Complete the sentences.

The ratio of counters to marbles is ☐ : ☐

The ratio of marbles to cubes is ☐ : ☐

The ratio of cubes to counters is ☐ : ☐

The ratio of counters to cubes is ☐ : ☐

The ratio of counters to cubes to marbles is ☐ : ☐ : ☐

4 Brett has drawn some triangles and squares.

The ratio of triangles to squares is 1 : 3

a) Are there more triangles or more squares? _____

Explain how you know.

_____

_____

b) Brett has drawn more than 10 shapes.

Draw what Brett might have drawn.

© White Rose Maths 2019

5

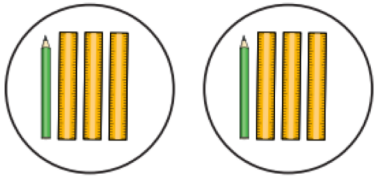

Here are some rulers and some pencils.

a) What is the ratio of pencils to rulers? ☐ : ☐

b)

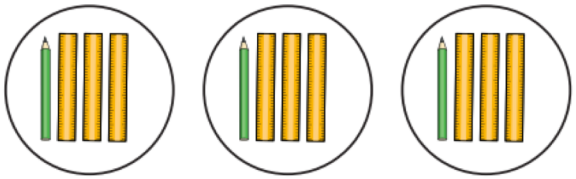

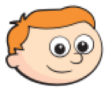

Here are some more rulers and pencils.

The ratio of pencils to rulers is the same as in part a).

Ron

Ron is wrong because there are more pencils and more rulers.

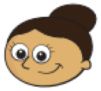

Dora

Who is correct? _____

Explain your answer.

_____

_____

6

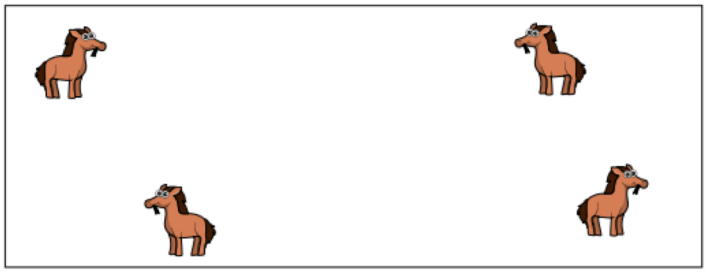

The ratio of horses to chickens in a field is 2 : 5

Here are the horses. Draw the chickens.

7 Shade squares so that the ratio of shaded to non-shaded squares is 1 : 4

a) 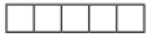

b) 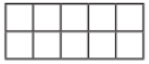

c) 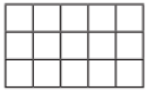

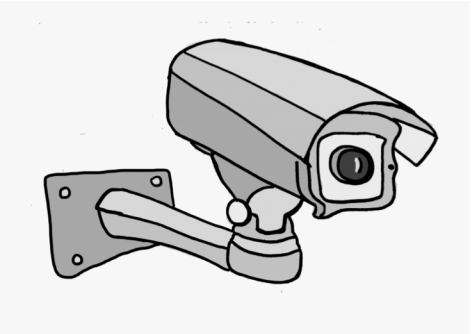

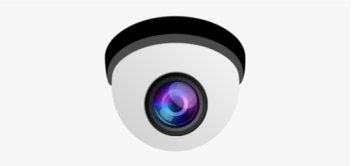

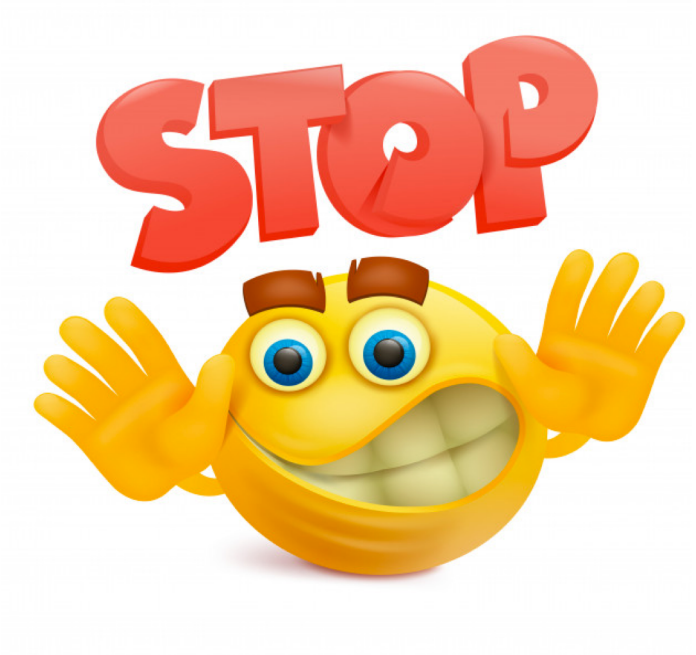

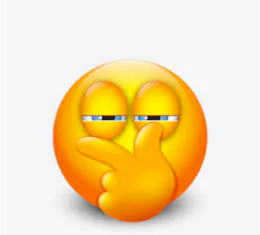

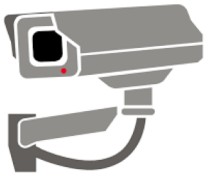

Ext: A box contains dark, white and milk chocolates.

$\frac{3}{8}$ of the box are dark chocolates.

$\frac{1}{2}$ of the box are milk chocolates.

The rest are white chocolates.

What does each ratio represent?

a) 1 : 3

_____

b) 4 : 1

_____

c) 3 : 5

_____

© White Rose Maths 2019

The next two slides contain the answers should you wish to check you work and reflect on what you understand.

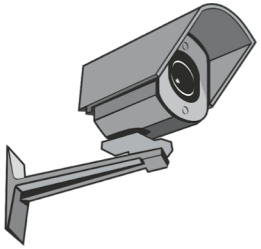

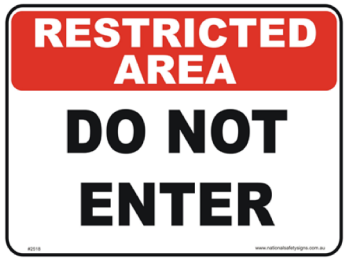

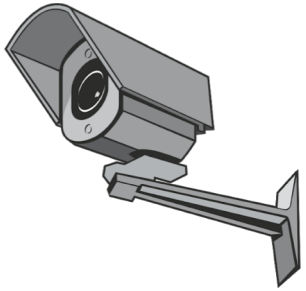

Introducing the ratio symbol

1

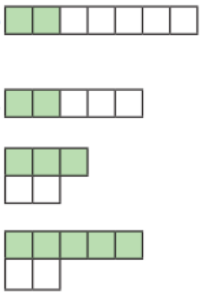

The ratios show shaded parts to non-shaded parts.

Match the ratios, statements and bar models.

2 : 3	five to two	
5 : 2	three to two	
2 : 5	two to three	
3 : 2	two to five	

2

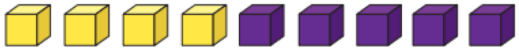

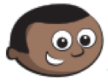

Mo: The ratio of purple to yellow is 5 : 4

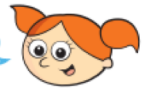

Alex: It is 4 : 5

Who is correct? Mo

Explain your answer.

There are 5 purple and 4 yellow.

3

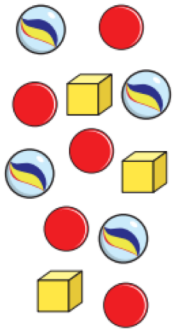

Dani has some counters, cubes and marbles.

Complete the sentences.

The ratio of counters to marbles is 5 : 4

The ratio of marbles to cubes is 4 : 3

The ratio of cubes to counters is 3 : 5

The ratio of counters to cubes is 5 : 3

The ratio of counters to cubes to marbles is 5 : 3 : 4

4 Brett has drawn some triangles and squares.

The ratio of triangles to squares is 1 : 3

a) Are there more triangles or more squares? Squares

Explain how you know.

For every 1 triangle there are 3 squares.

b) Brett has drawn more than 10 shapes.

Draw what Brett might have drawn.

e.g.

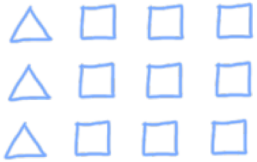

© White Rose Maths 2019

5

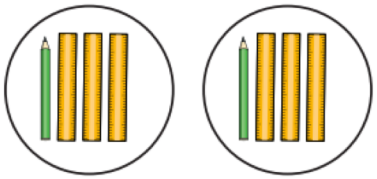

Here are some rulers and some pencils.

a) What is the ratio of pencils to rulers? 1 : 3

b)

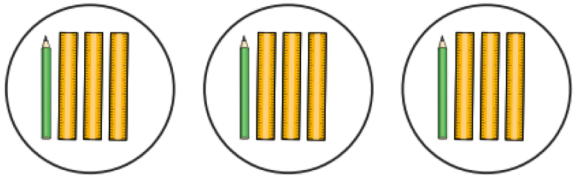

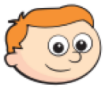

Here are some more rulers and pencils.

Ron

The ratio of pencils to rulers is the same as in part a).

Ron is wrong because there are more pencils and more rulers.

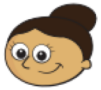

Dora

Who is correct? Ron

Explain your answer.

There are still 3 rulers for every 1 pencil.

6

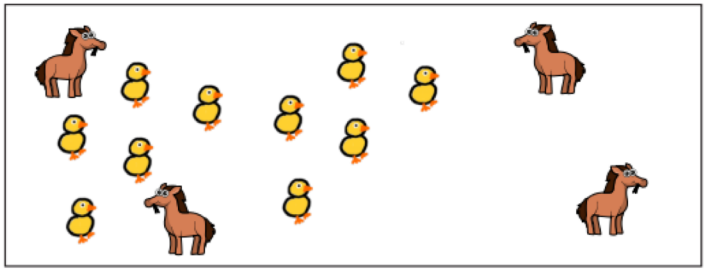

The ratio of horses to chickens in a field is 2 : 5

Here are the horses. Draw the chickens.

7 Shade squares so that the ratio of shaded to non-shaded squares is 1 : 4

a) 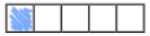

b) 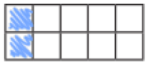

c) 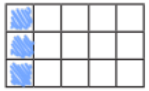

Ext: A box contains dark, white and milk chocolates.

$\frac{3}{8}$ of the box are dark chocolates.

$\frac{1}{2}$ of the box are milk chocolates.

The rest are white chocolates.

What does each ratio represent?

a) 1 : 3

white to dark

b) 4 : 1

milk to white

c) 3 : 5

dark to not dark

© White Rose Maths 2019